Trinity College

WA Exams Practice Paper E, 2015

Question/Answer Booklet

MATHEMATICS SPECIALIST UNIT 1

Section One: Calculator-free

If required by your examination administrator, please place your student identification label in this box

Student Number: In figures

In words _____

Your name _____

Time allowed for this section

Reading time before commencing work: five minutes
Working time for this section: fifty minutes

Materials required/recommended for this section

To be provided by the supervisor

This Question/Answer Booklet
Formula Sheet

To be provided by the candidate

Standard items: pens (blue/black preferred), pencils (including coloured), sharpener, correction fluid/tape, eraser, ruler, highlighters

Special items: nil

Important note to candidates

No other items may be taken into the examination room. It is **your** responsibility to ensure that you do not have any unauthorised notes or other items of a non-personal nature in the examination room. If you have any unauthorised material with you, hand it to the supervisor **before** reading any further.

Structure of this paper

Section	Number of questions available	Number of questions to be answered	Working time (minutes)	Marks available	Percentage of exam
Section One: Calculator-free	7	7	50	52	35
Section Two: Calculator-assumed	13	13	100	98	65
			Total	150	100

Instructions to candidates

1. The rules for the conduct of Western Australian external examinations are detailed in the *Year 12 Information Handbook 2015*. Sitting this examination implies that you agree to abide by these rules.

2. Write your answers in this Question/Answer Booklet.

3. You must be careful to confine your response to the specific question asked and to follow any instructions that are specified to a particular question.

4. Spare pages are included at the end of this booklet. They can be used for planning your responses and/or as additional space if required to continue an answer.
   - Planning: If you use the spare pages for planning, indicate this clearly at the top of the page.
   - Continuing an answer: If you need to use the space to continue an answer, indicate in the original answer space where the answer is continued, i.e. give the page number. Fill in the number of the question that you are continuing to answer at the top of the page.

5. **Show all your working clearly**. Your working should be in sufficient detail to allow your answers to be checked readily and for marks to be awarded for reasoning. Incorrect answers given without supporting reasoning cannot be allocated any marks. For any question or part question worth more than two marks, valid working or justification is required to receive full marks. If you repeat any question, ensure that you cancel the answer you do not wish to have marked.

6. It is recommended that you **do not use pencil**, except in diagrams.

7. The Formula Sheet is **not** to be handed in with your Question/Answer Booklet.

Section One: Calculator-free **(52 Marks)**

This section has **seven (7)** questions. Answer **all** questions. Write your answers in the spaces provided.

Working time for this section is 50 minutes.

Question 1 **(6 marks)**

The points A, B and C have coordinates (4, 6), (10, -2) and (7, 10) respectively.

(a) Find the vector $\overrightarrow{BC}$. (1 mark)

(b) Find $|\overrightarrow{AB}|$ (2 marks)

(c) The point D divides the line segment CB internally in the ratio 2:3.

Find the position vector of the point D. (3 marks)

Question 2 **(8 marks)**

A simple type of robot can be programmed to travel in a straight line with constant velocity.

Relative to an origin O, robot A leaves position $-13\mathbf{i}+22\mathbf{j}$ m and travels with velocity $3\mathbf{i}-2\mathbf{j}$ m/s.

One second later, robot B starts from position $5\mathbf{i}+15\mathbf{j}$ m and travels with velocity $-4\mathbf{i}-\mathbf{j}$ m/s.

(a) Calculate the position and velocity of robot A relative to robot B at the instant robot B starts and hence explain why the robots will not collide. (4 marks)

(b) Robot C, travelling with velocity $8\mathbf{i}-7\mathbf{j}$ m/s, leaves its initial position five seconds after A starts and collides with B, three seconds later. Determine the initial position of robot C. (4 marks)

Question 3 **(6 marks)**

A true statement is 'if a hexagon is regular then it has six sides of equal length'.

(a) Write the contrapositive of the statement and explain whether or not the contrapositive is also true. (2 marks)

(b) Write the inverse of the statement and explain whether or not the inverse is also true. (2 marks)

(c) Write the converse of the statement and explain whether or not the converse is also true. (2 marks)

Question 4 **(10 marks)**

(a) Determine the values of the pronumerals a, b and c in the diagrams below.

(i)

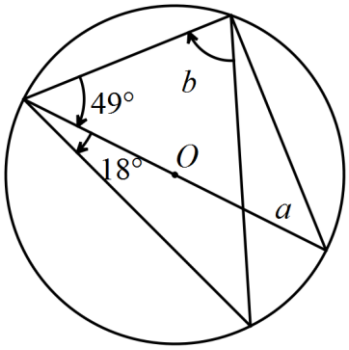

(2 marks)

(ii)

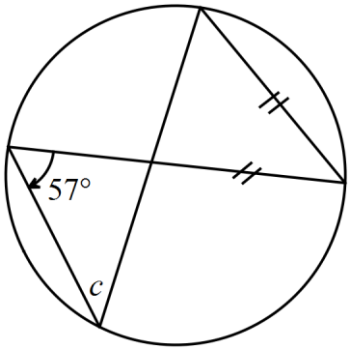

(2 marks)

(b)

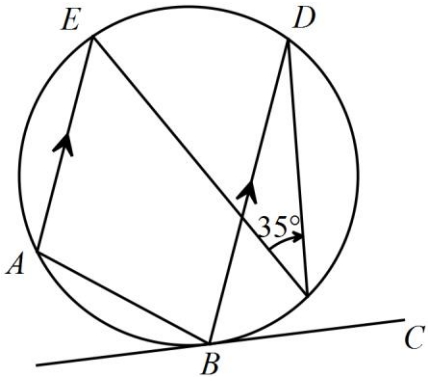

Determine the size of angle ABC. (2 marks)

(b)

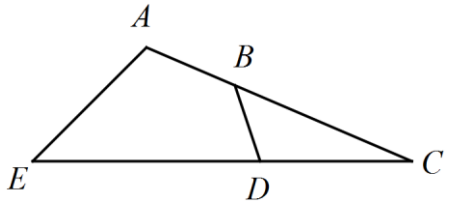

In the figure below, $AB = 2$, $BC = 4$, $CD = 3$ and $DE = 5$ cm. Prove that $ABDE$ is a cyclic quadrilateral. (4 marks)

Question 5 **(7 marks)**

A (2, 3), B (1, -2) and C (-3, 1) are the vertices of a triangle.

(a) State the vector $\overrightarrow{AC}$. (1 mark)

(b) Determine the exact value of $|\overrightarrow{BC}|$. (2 marks)

(c) Determine all vectors of magnitude 10 that are

(i) parallel to $\overrightarrow{BC}$. (2 marks)

(ii) perpendicular to $\overrightarrow{AC}$. (2 marks)

Question 6 **(7 marks)**

(a) Use the method of contradiction to prove that a triangle with sides of 5 cm, 5 cm and 7 cm is not right angled. (4 marks)

(b) Use the fact the angles on a straight line are supplementary to prove that the angle sum of a triangle is 180°. (3 marks)

Question 7 **(8 marks)**

Two vectors are $\mathbf{c} = 3\mathbf{i} - 4\mathbf{j}$ and $\mathbf{d} = -12\mathbf{i} + 5\mathbf{j}$.

(a) Find

(i) $5\mathbf{c} + \mathbf{d}$ (1 mark)

(ii) $|\mathbf{d}|$ (1 mark)

(iii) $-|\mathbf{c}|\mathbf{d}$ (2 marks)

(b) Find $\mathbf{e}$ and $\mathbf{f}$ if $2\mathbf{e} + \mathbf{f} = 2\mathbf{c}$ and $\mathbf{e} - \mathbf{f} = \mathbf{d}$. (4 marks)

End of questions

Additional working space

Question number: _____

This examination paper may be freely copied, or communicated on an intranet, for non-commercial purposes within educational institutes that have purchased the paper from WA Examination Papers provided that WA Examination Papers is acknowledged as the copyright owner. Teachers within Trinity College may change the paper provided that WA Examination Paper's moral rights are not infringed.

Copying or communication for any other purposes can only be done within the terms of the Copyright Act or with prior written permission of WA Examination papers.

Published by WA Examination Papers
PO Box 445 Claremont WA 6910